Angles in a right angle

Name:	Class:	Date:

Mark	/ 10	%

1

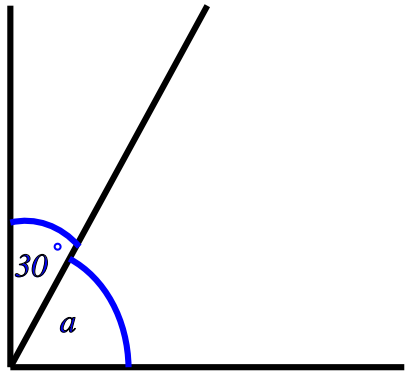

) Find the value of a [1]

$a =$ ____ °

2

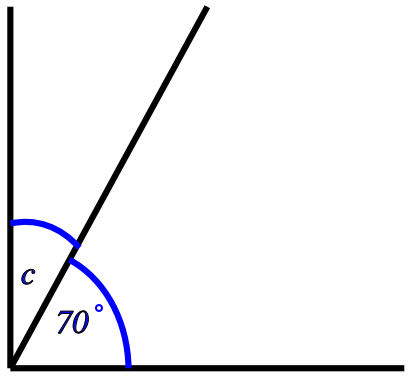

) Find the value of c [1]

$c =$ ____ °

Copyright Mathster.com 2014. Licensed by Your School with permission to redistribute

3)

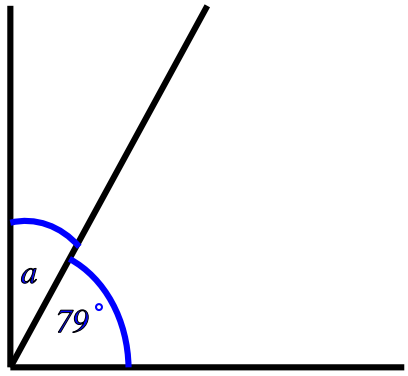

Find the value of a [1]

$a =$ ____ °

4)

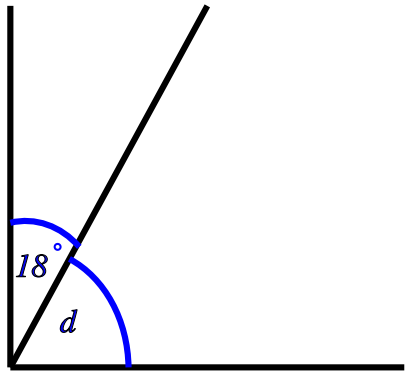

Find the value of d [1]

$d =$ ____ °

5)

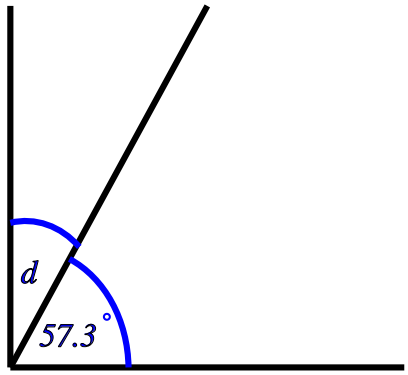

Find the value of d [1]

$d =$ ____ °

Copyright Mathster.com 2014. Licensed by Your School with permission to redistribute

6)

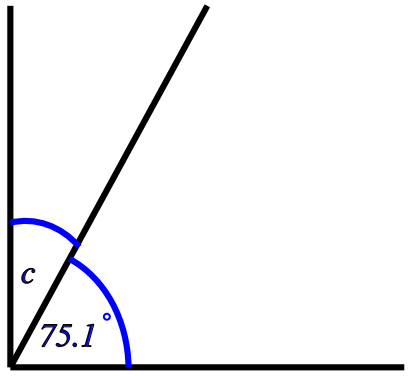

Find the value of c [1]

$c =$ ____ °

7)

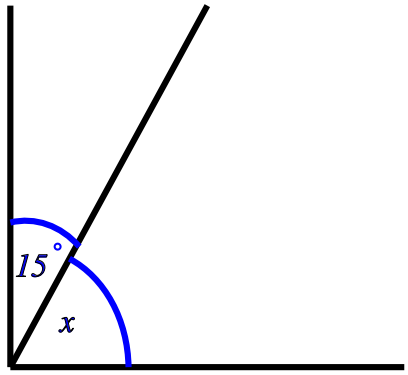

Find the value of x, **giving a reason for your answer**. [1]

$x =$ ____ °

Reason:

8) What is the complement of 45°? ____ ° [1]

9) What is the complement of 65°? ____ ° [1]

10) What is the complement of 18.9°? ____ ° [1]

Copyright Mathster.com 2014. Licensed by Your School with permission to redistribute

Solutions for the assessment Angles in a right angle

1) $a = 60°$

2) $c = 20°$

3) $a = 11°$

4) $d = 72°$

5) $d = 32.7°$

6) $c = 14.9°$

7) $x = 75°$ (Angles in a right-angle sum to 90°)

8) 45°

9) 25°

10) 71.1°

Copyright Mathster.com 2014. Licensed by Your School with permission to redistribute